Name:_____

Ms. Oli

Counting Objects

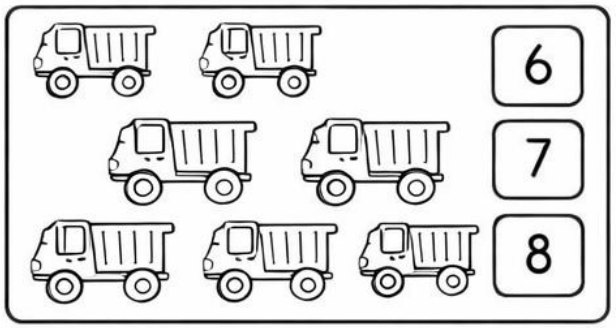

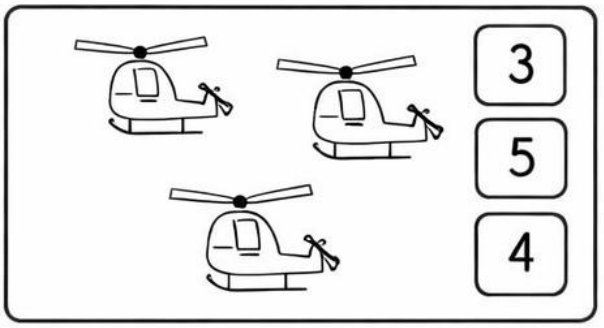

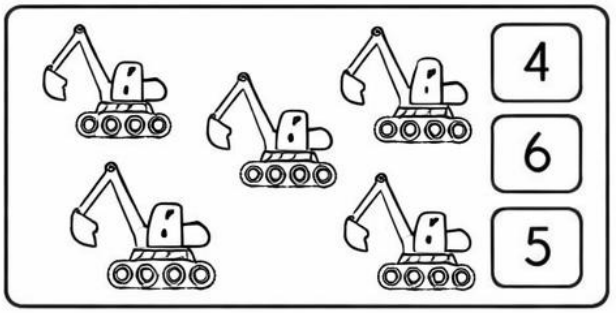

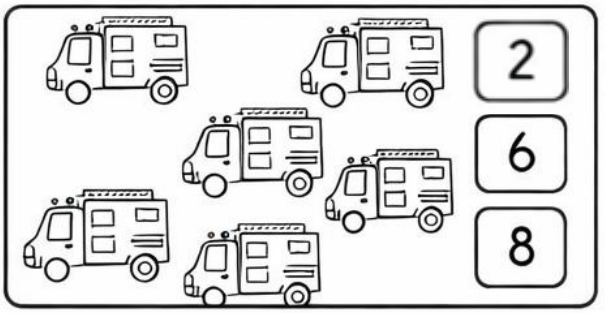

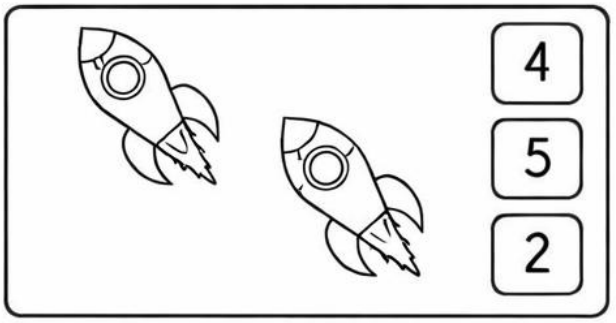

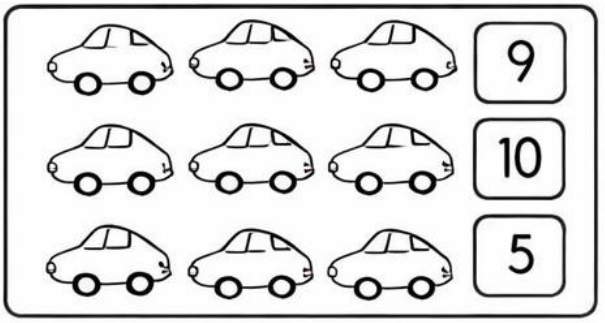

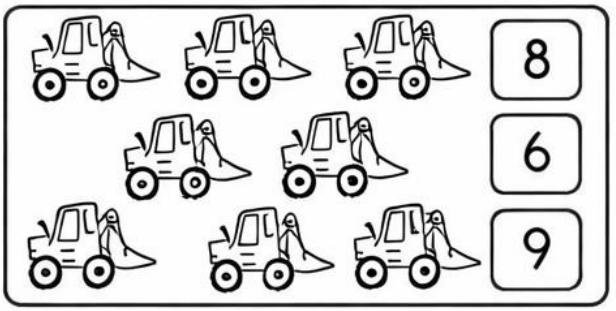

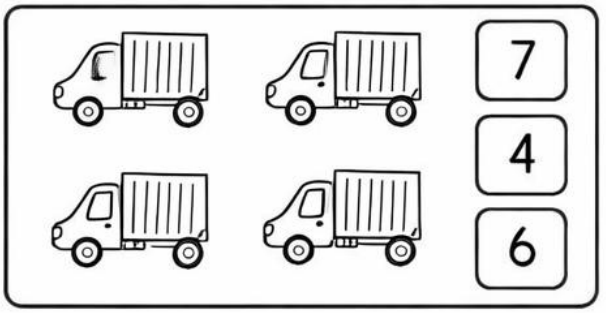

Directions: Count the objects and encircle the right number.